Side-by-Side

Symmetry

2nd GRADE

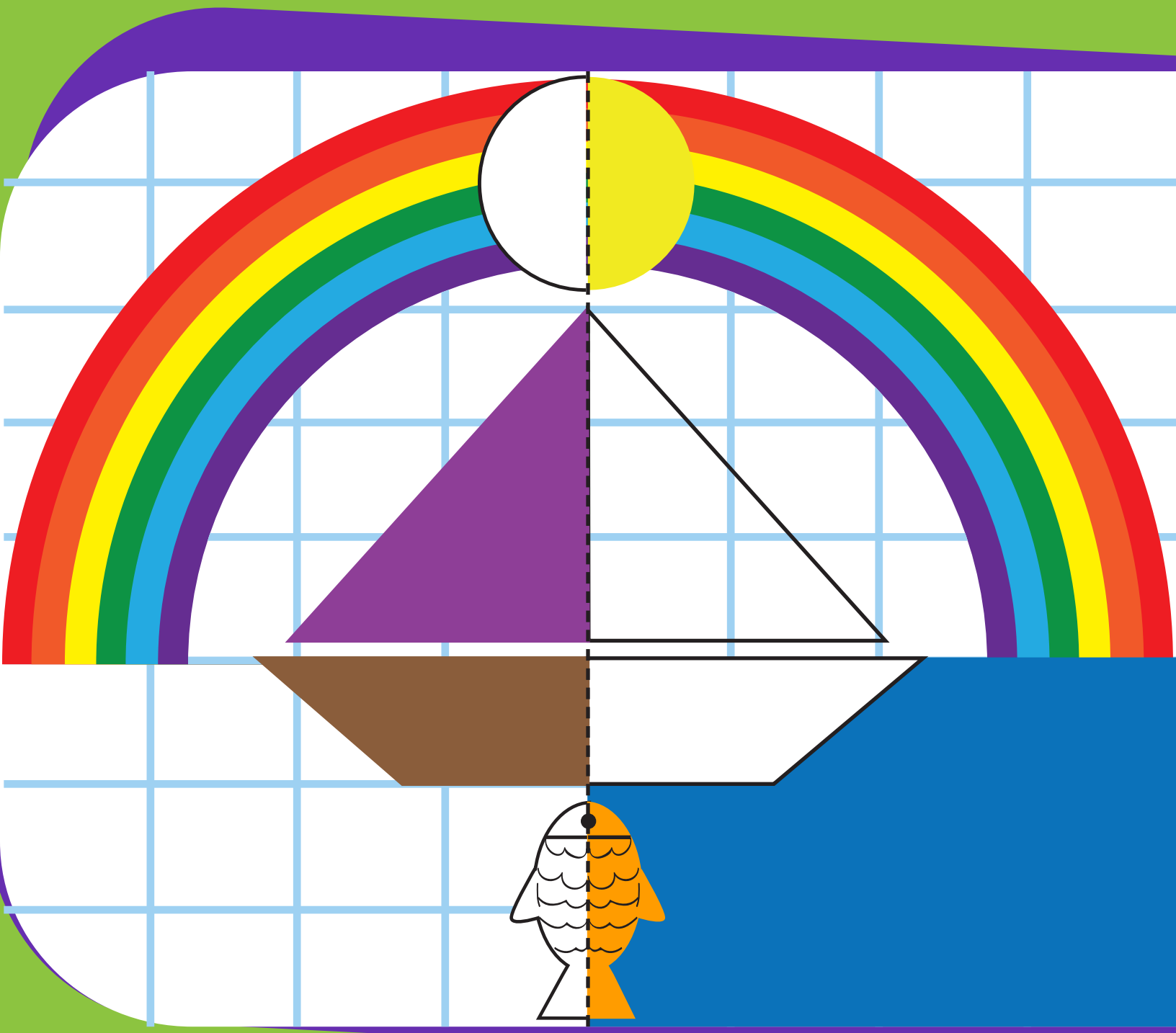

Table of Contents

Side-by-Side Symmetry

Your Half, My Half
Symmetrical Shapes
Lines of Symmetry
Symmetry
Mirror, Mirror
Sailing the Sea
Learning About Symmetry
Busy Bee
Math Symmetry #1
Math Symmetry #2
Symmetry in Architecture
Symmetry in Animals
Symmetry in Nature
Symmetry Scavenger Hunt

Certificate of Completion

Your Half, My Half

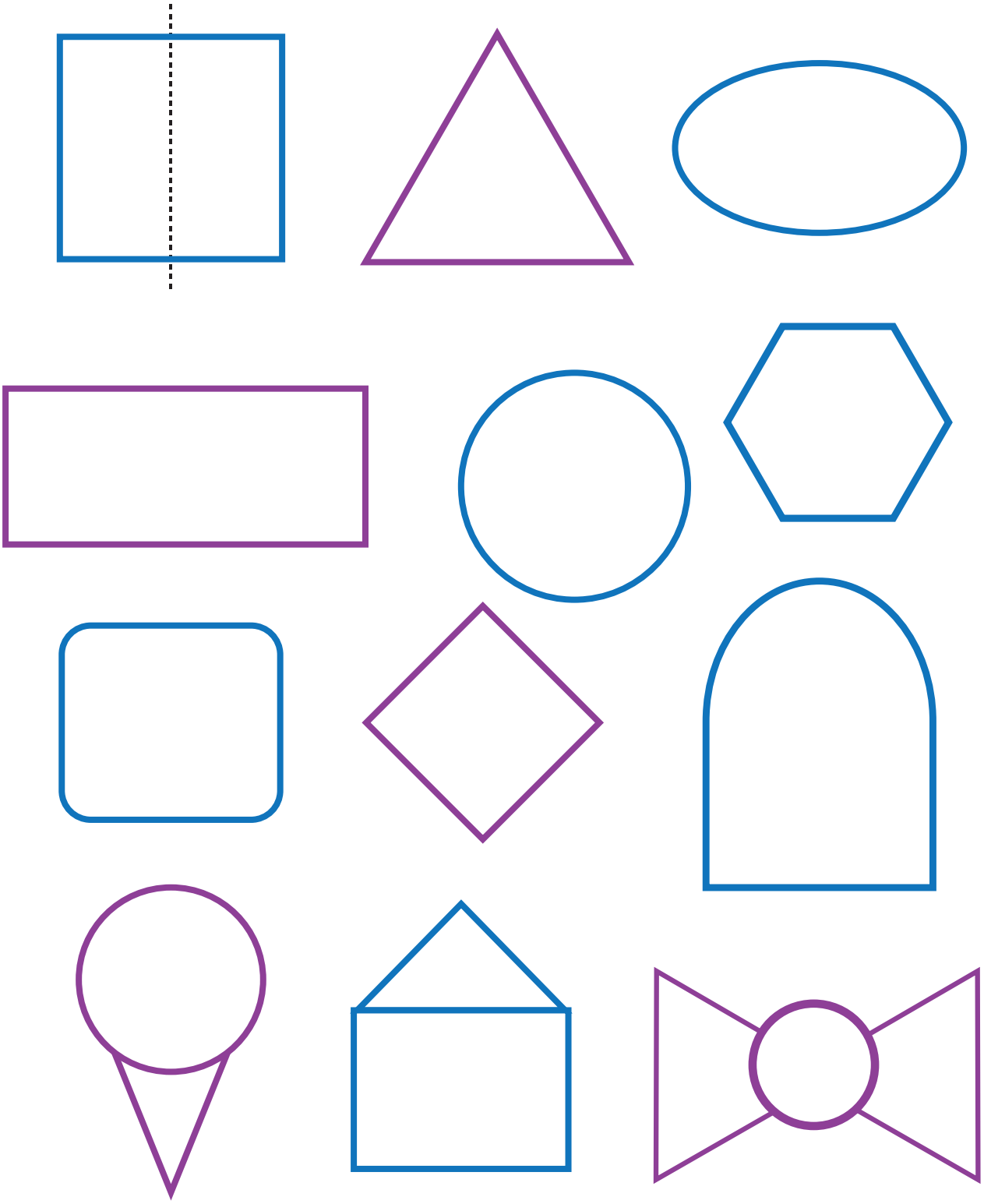

Can you draw a line to divide these shapes in half evenly?
Some shapes can be divided two different ways.

Symmetrical Shapes

A symmetrical shape has two halves that look like mirror images of each other.
An asymmetrical shape has two halves that **do not** make a mirror image.

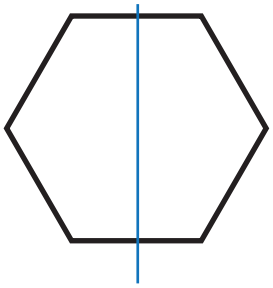

symmetrical

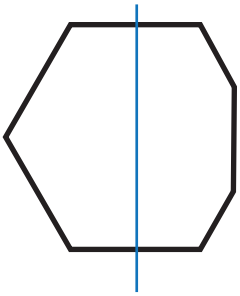

asymmetrical

Are these shapes symmetrical? Circle the correct answer.

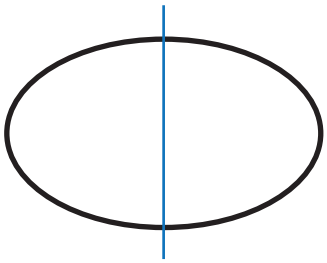

symmetrical asymmetrical

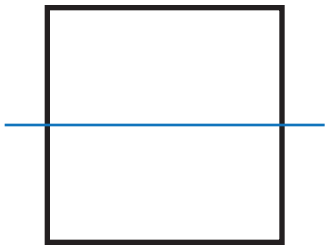

symmetrical asymmetrical

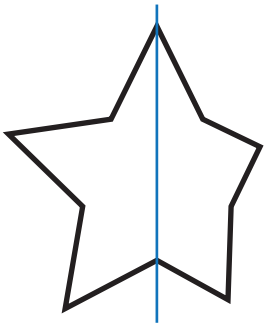

symmetrical asymmetrical

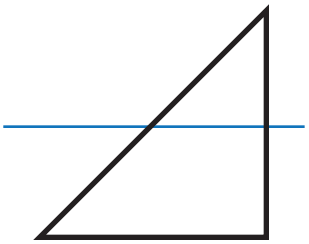

symmetrical asymmetrical

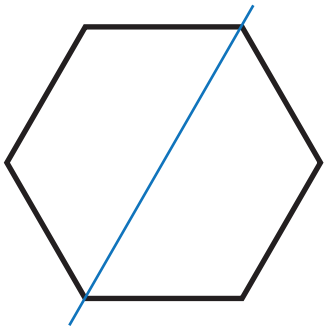

symmetrical asymmetrical

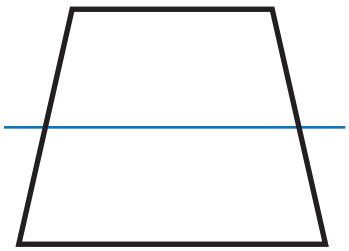

symmetrical asymmetrical

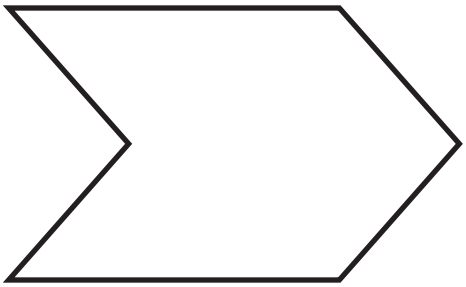

Draw a line of symmetry through the shape below.

Draw your own symmetrical shape!

Math
Geometry

Lines of Symmetry

If you fold a shape along its line of symmetry and each side matches the other side exactly, the shape has symmetry. Look at the letters below. Color the ones that have a correct line of symmetry.

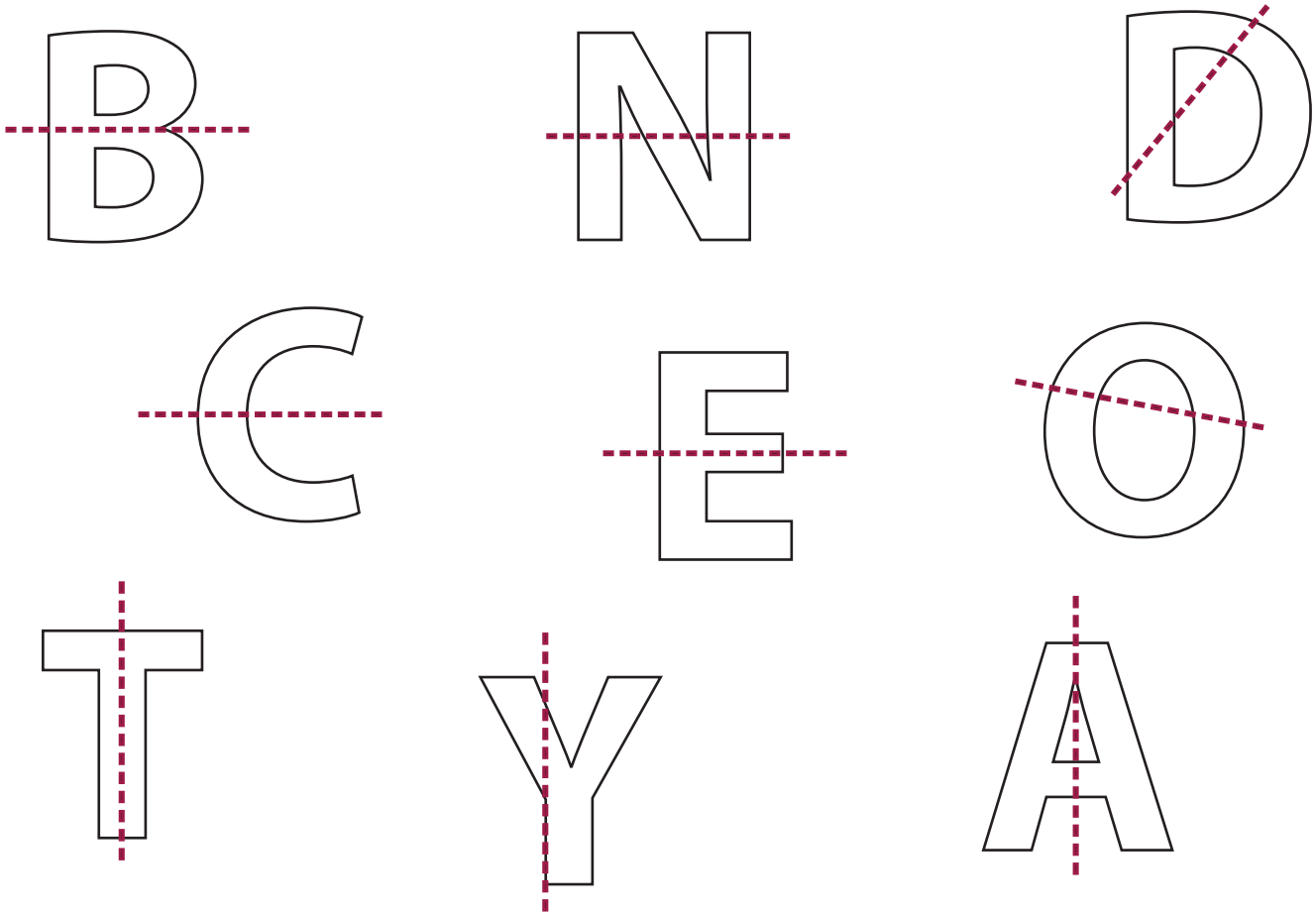

Draw a line of symmetry on each letter. Some shapes can have more than one line.

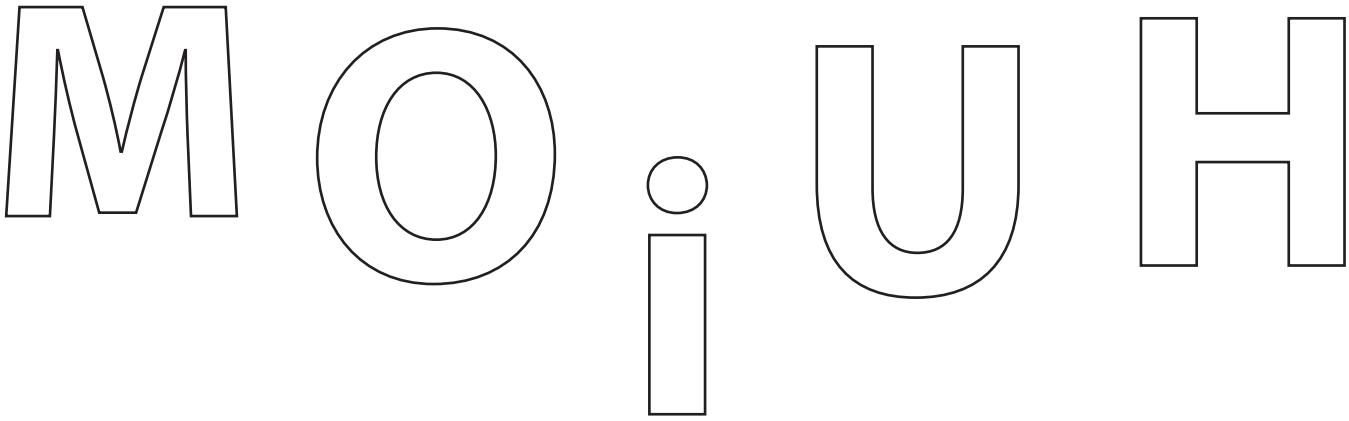

SYMMETRY

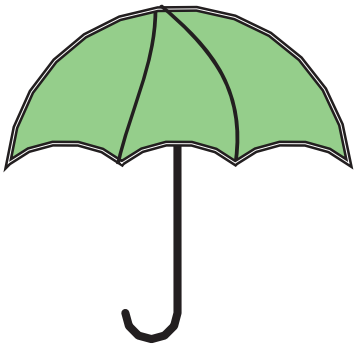

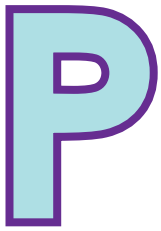

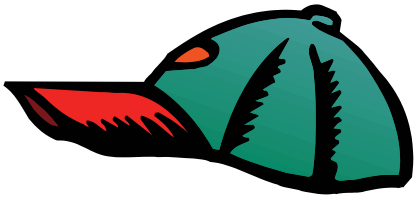

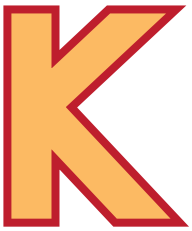

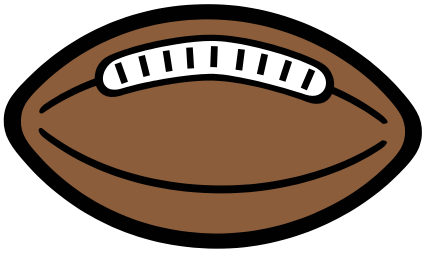

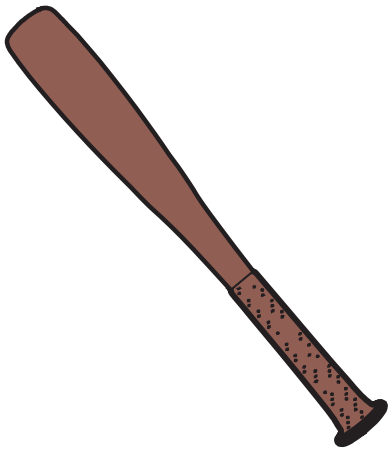

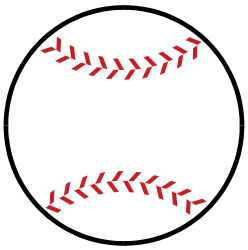

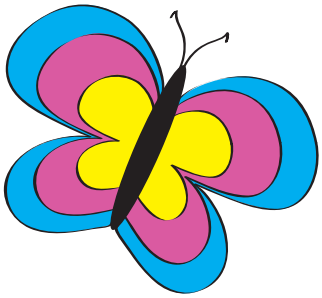

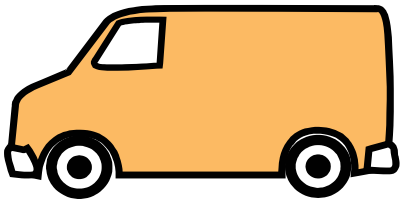

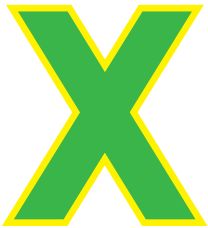

Circle the objects that are not symmetrical.

Mirror, Mirror

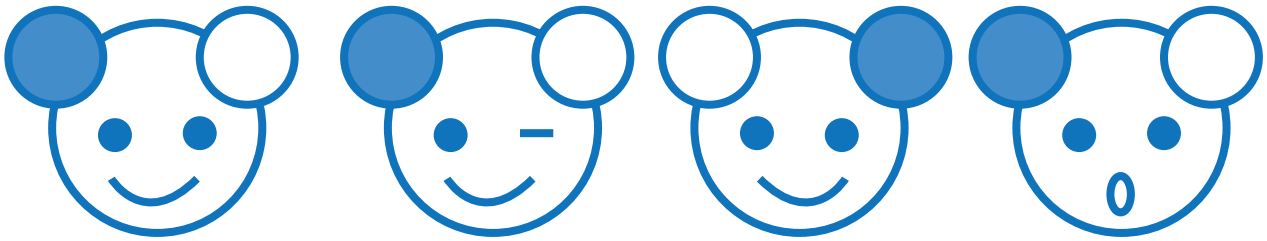

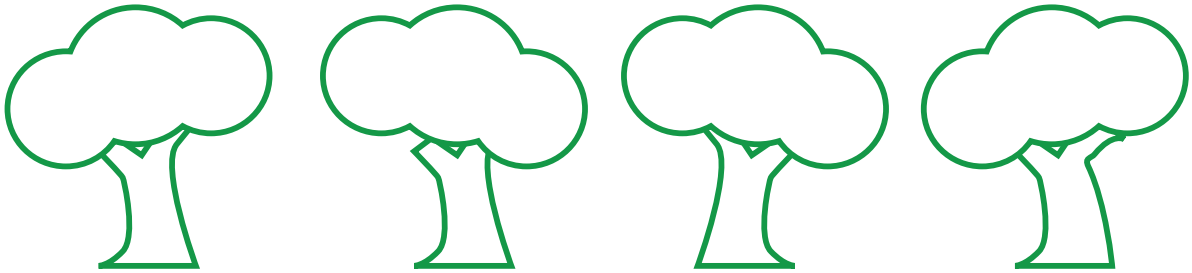

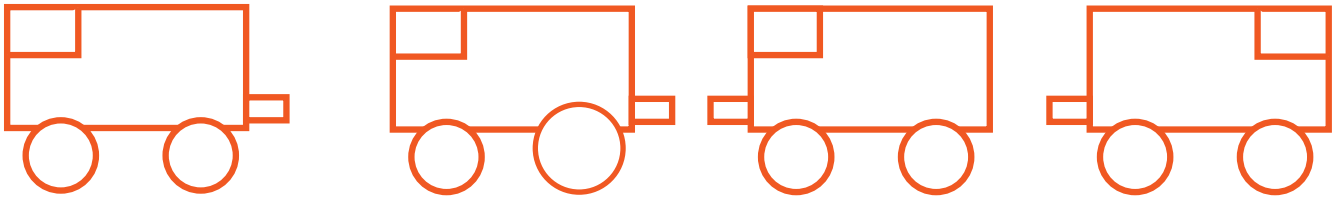

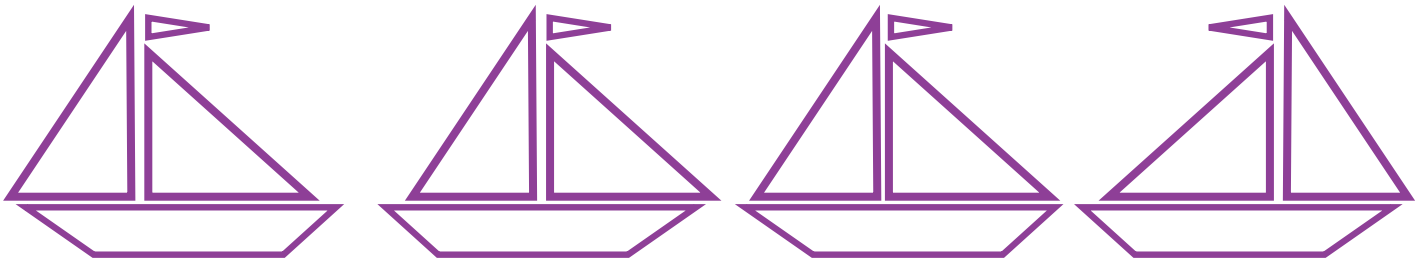

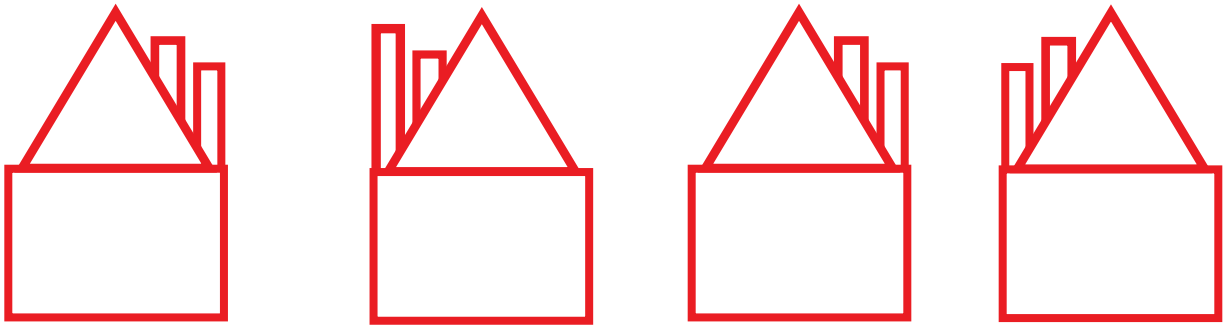

Which two images mirror each other? Circle them.

Sailing The Sea

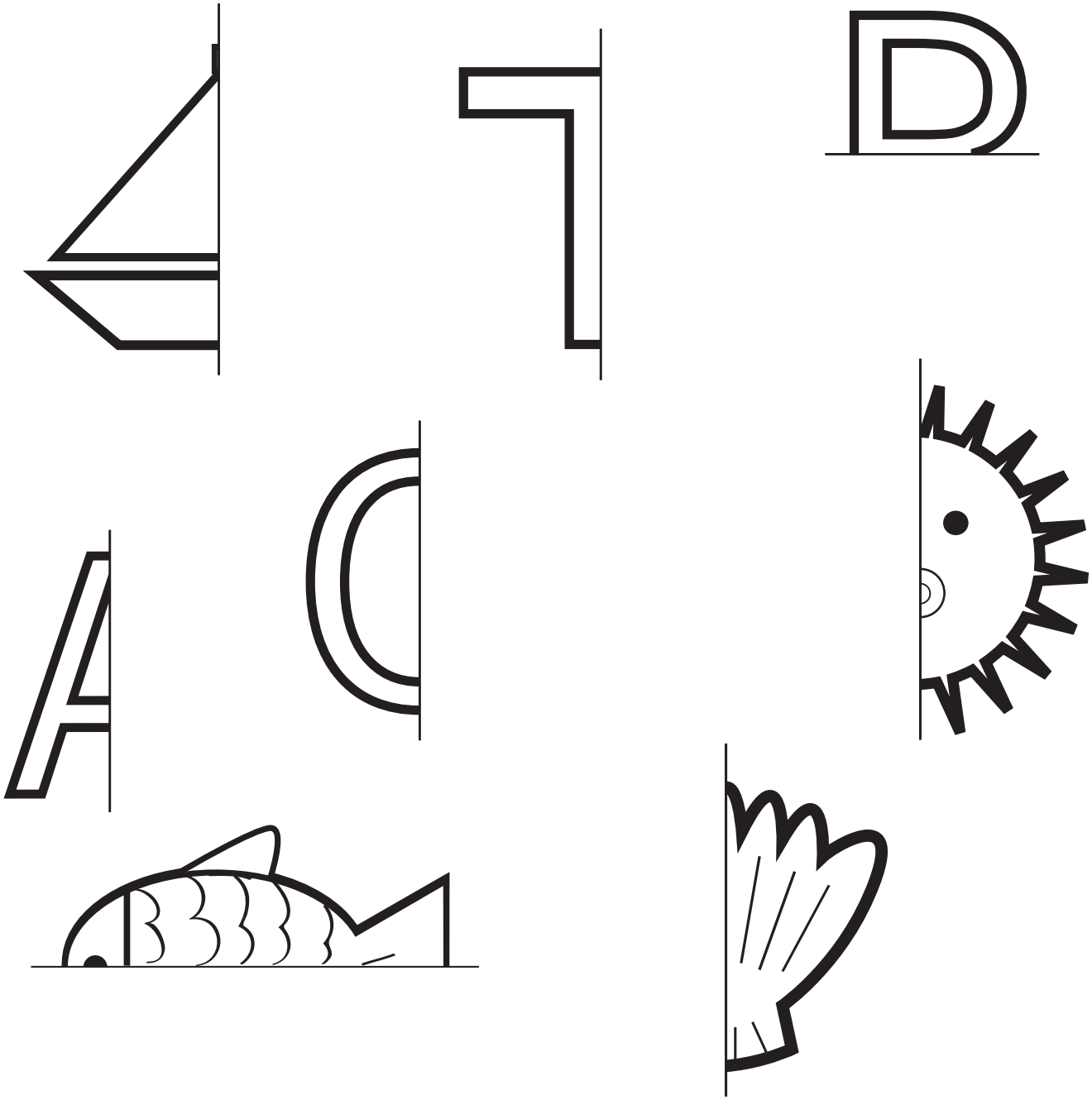

Draw the mirror image of each item below to complete a shape.

Do you see some letters?
Spell out a word using the letters you found. _____

Math
Geometry

Learning About Symmetry

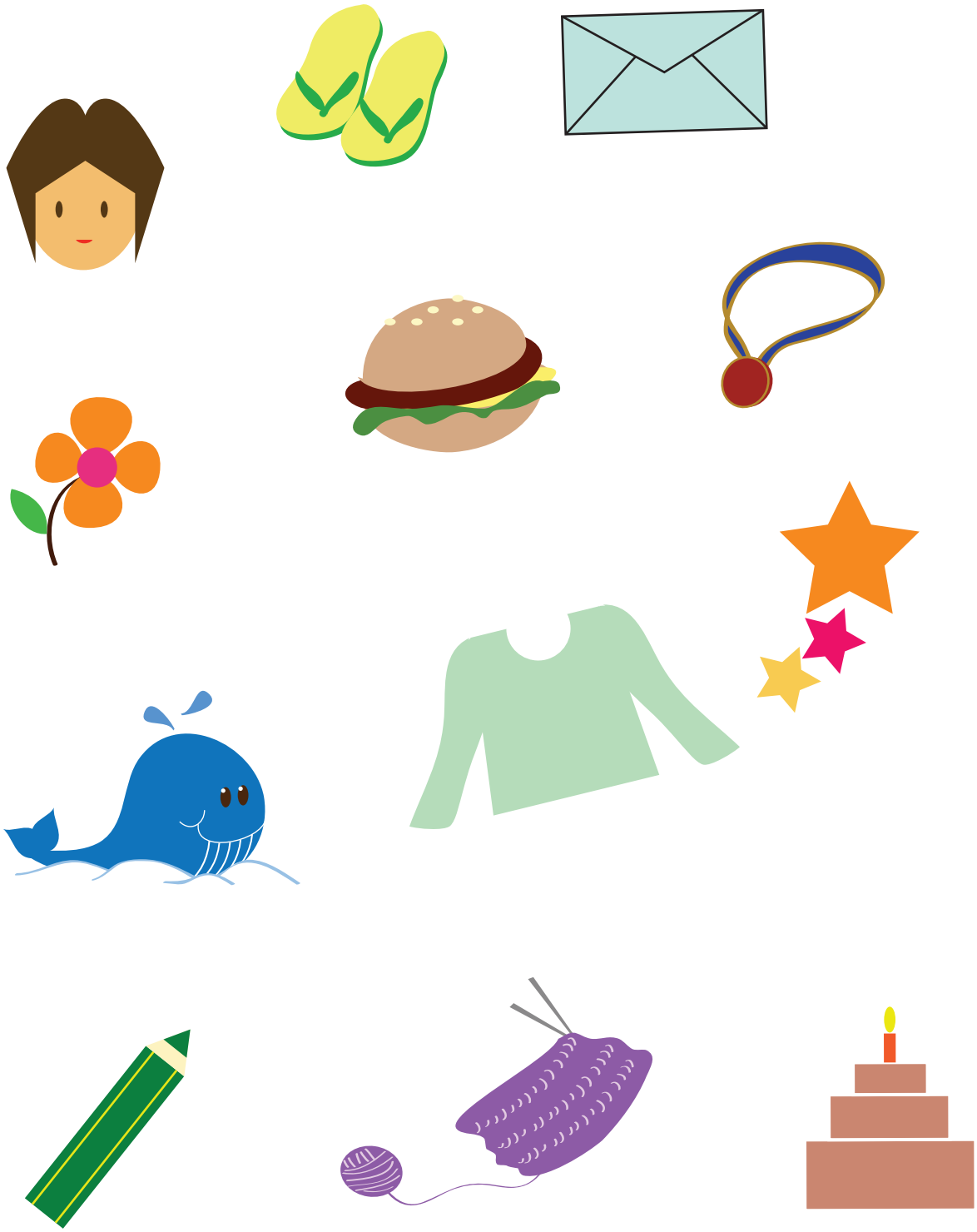

If you fold a shape and the two halves match up exactly, the shape has symmetry. Look at the shapes and figures below and circle the ones that have symmetry.

Busy Bee

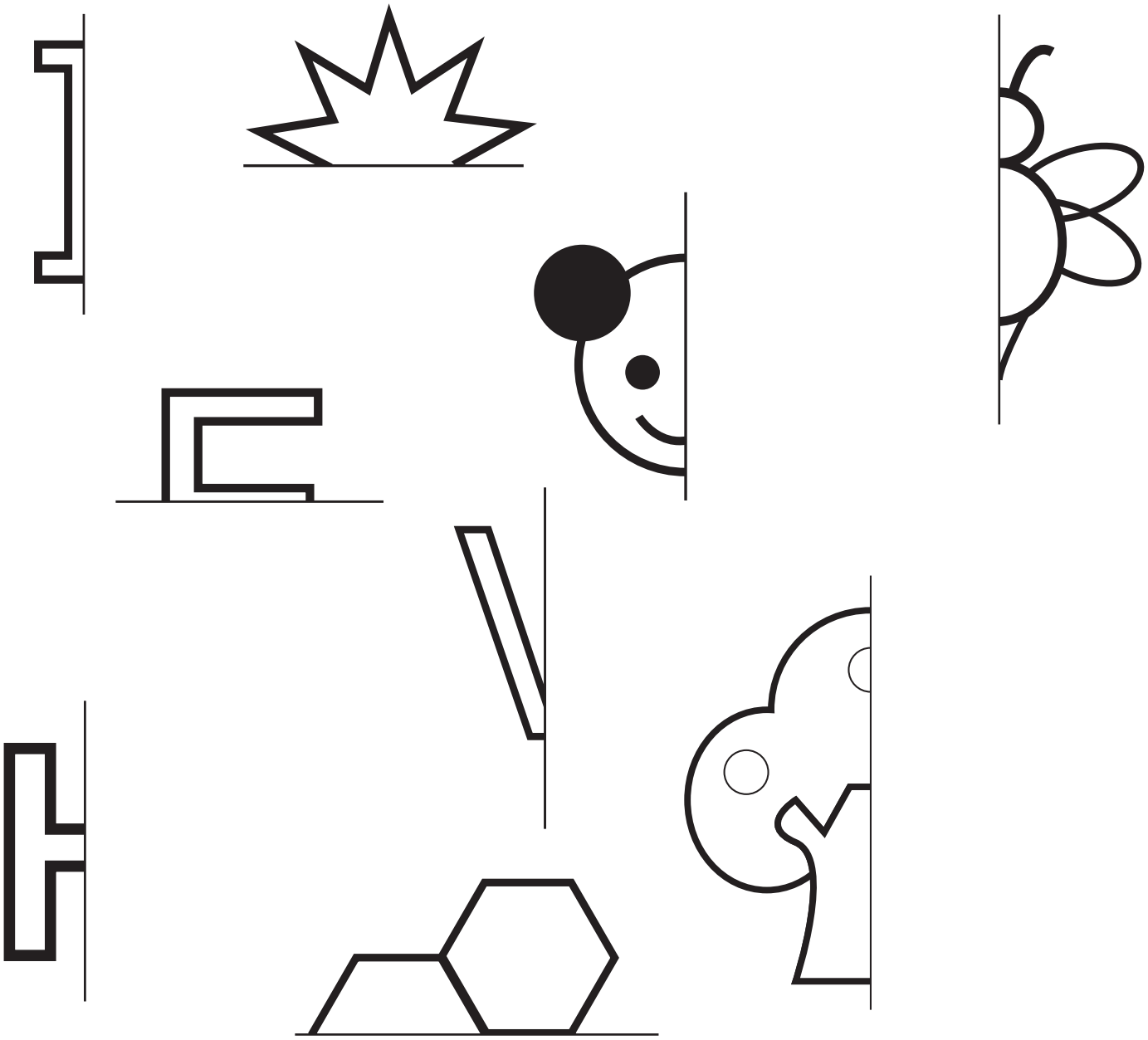

Draw the mirror image of each item below to complete a shape.

Do you see some letters?
Spell out a word using the letters you found. _____

2nd Grade Math

SYMMETRY

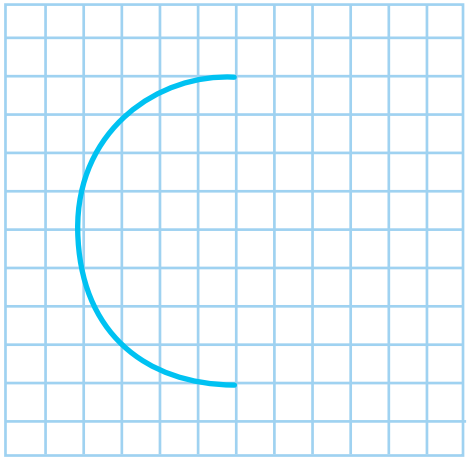

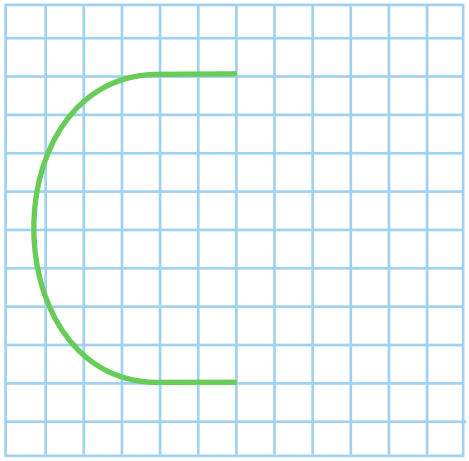

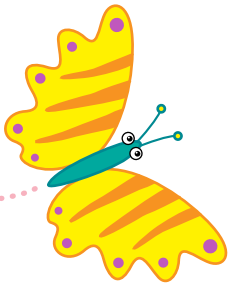

Complete the second half of each picture.

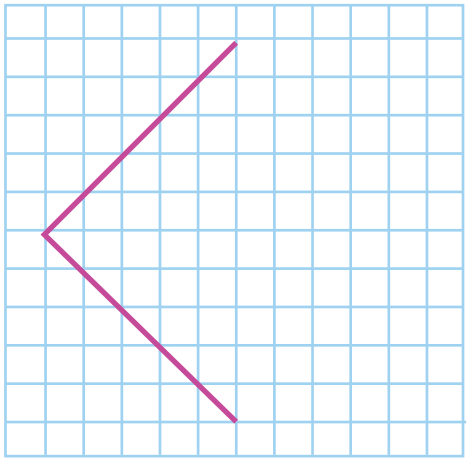

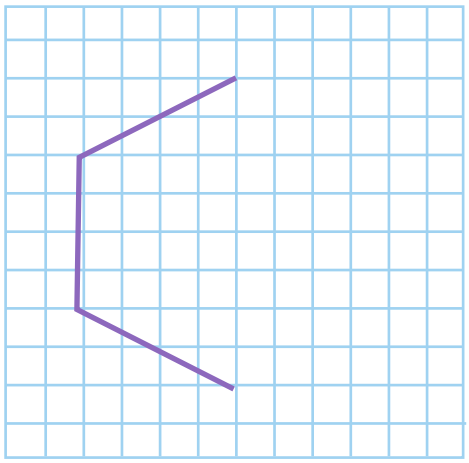

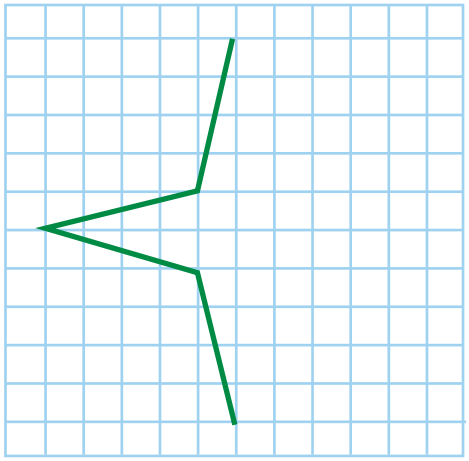

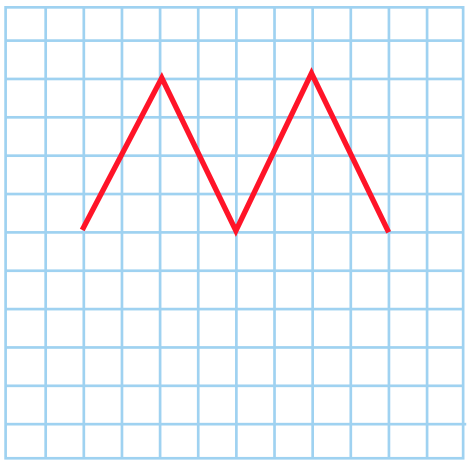

Q: Are butterfly wings symmetrical?

2nd Grade Math

SYMMETRY

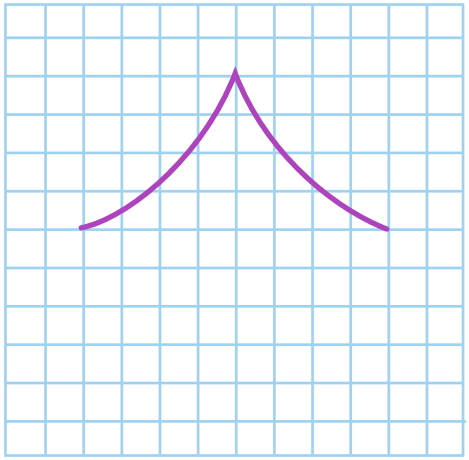

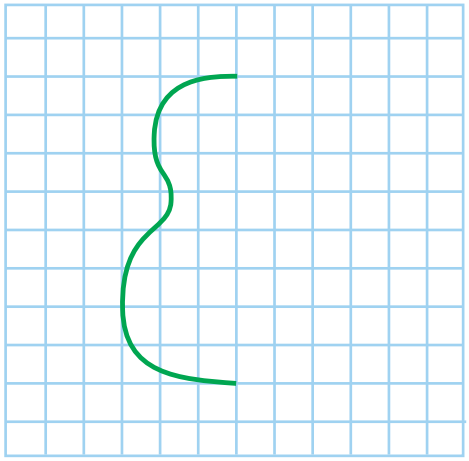

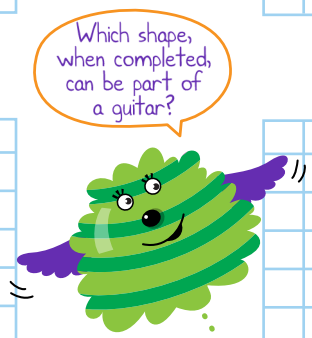

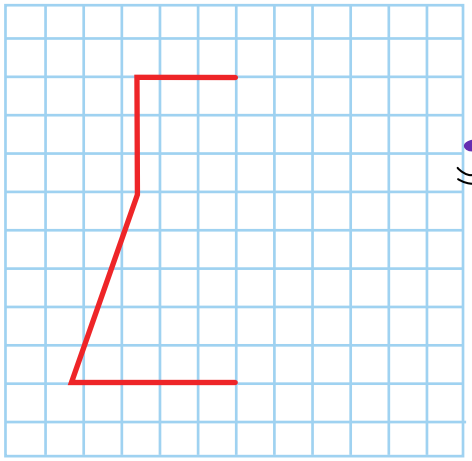

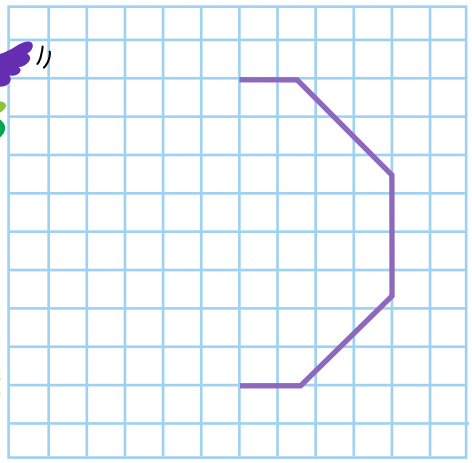

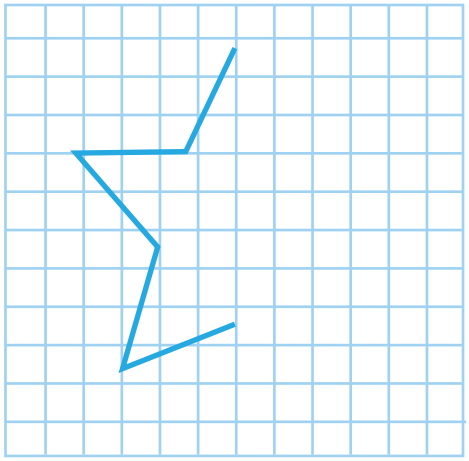

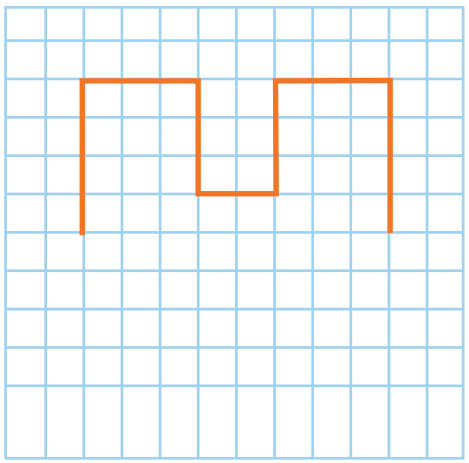

Complete the second half of each picture.

Symmetry In Architecture

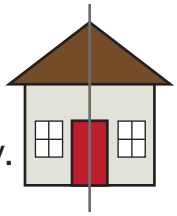

Draw a line through each structure to show its symmetry.

Pyramid

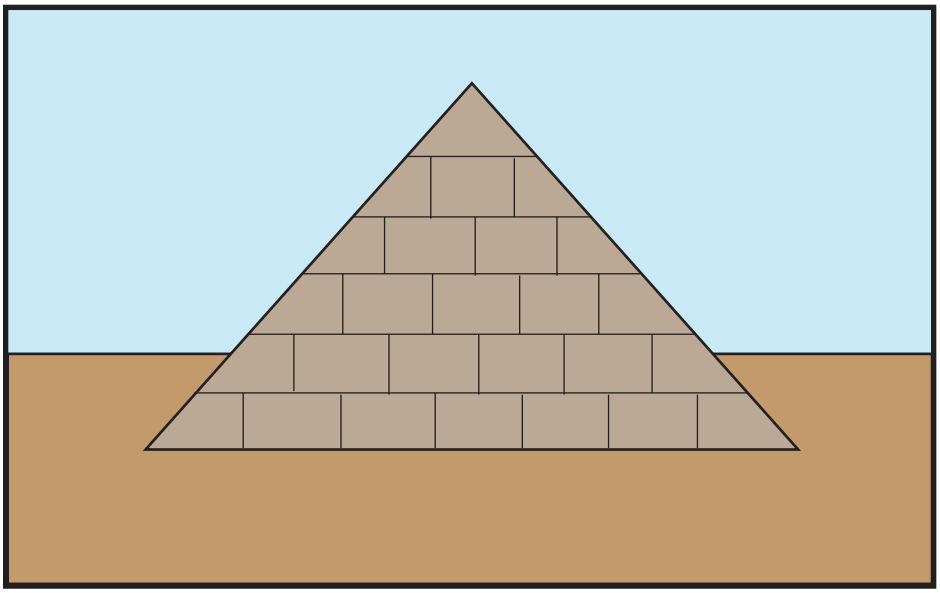

Eiffel Tower

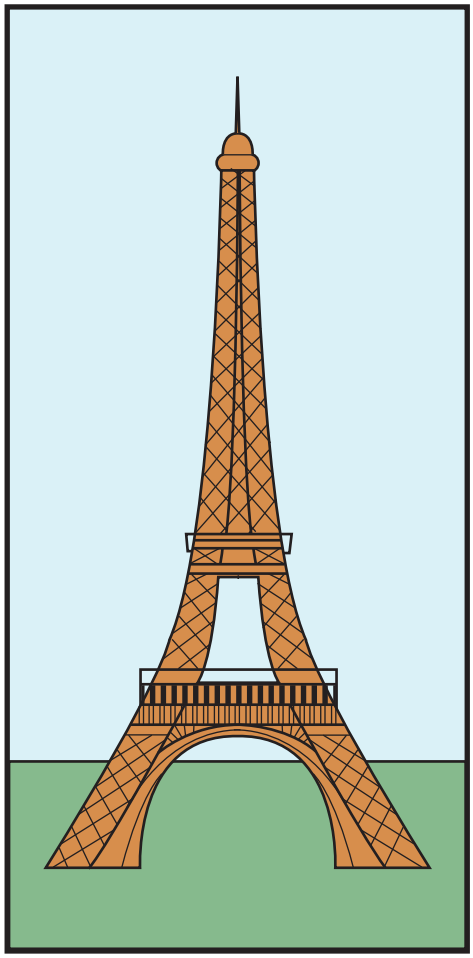

Golden Gate Bridge

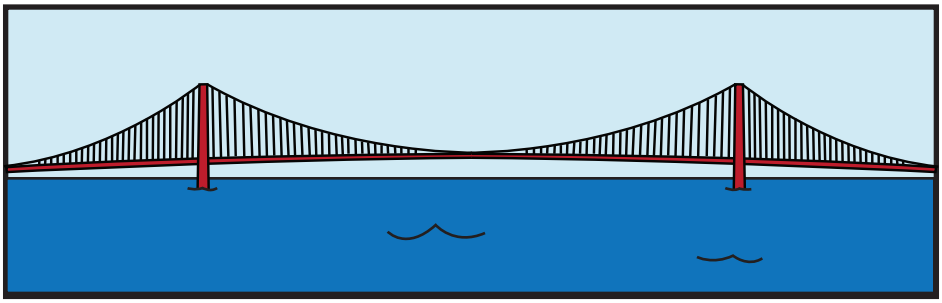

The White House

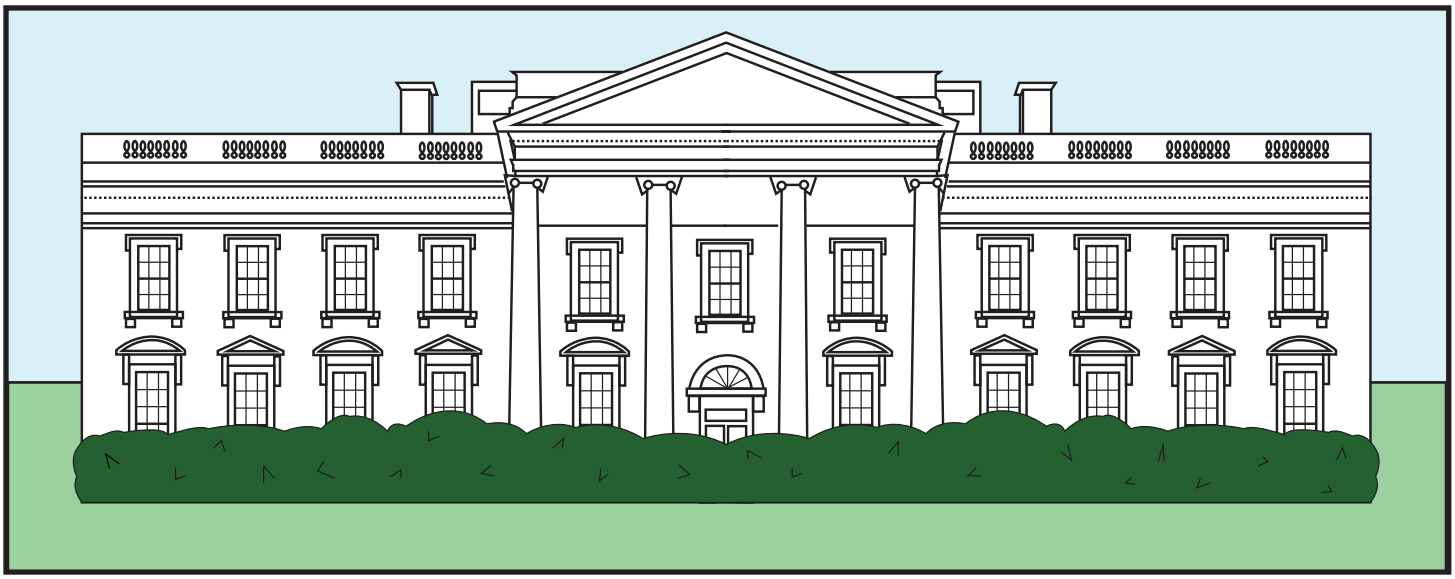

Symmetry In Architecture

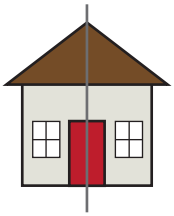

Now it's your turn! Using the space below, draw a structure that demonstrates symmetry.

Remember, whatever you draw on the right side must be drawn the same on the left side. Your structure must be balanced!

Symmetry In Animals

Draw a line through each animal
to show its symmetry.

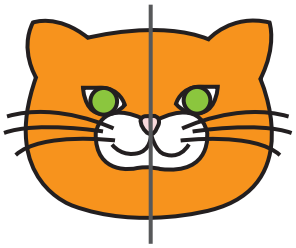

Ladybug

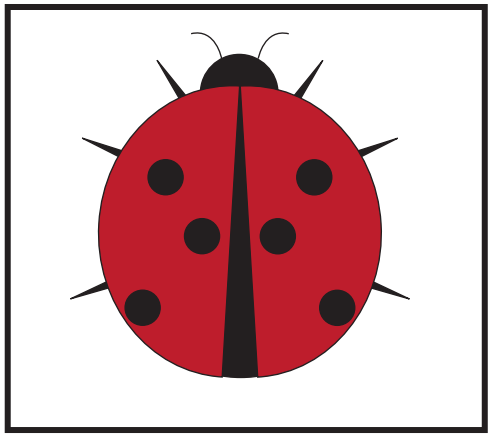

Starfish

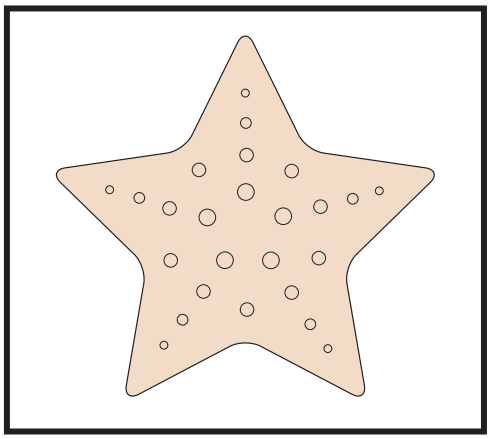

Sheep

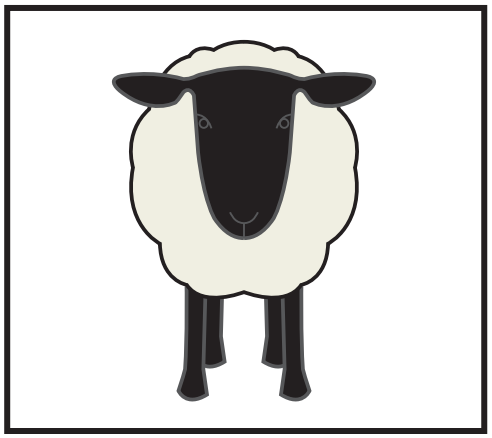

Pig

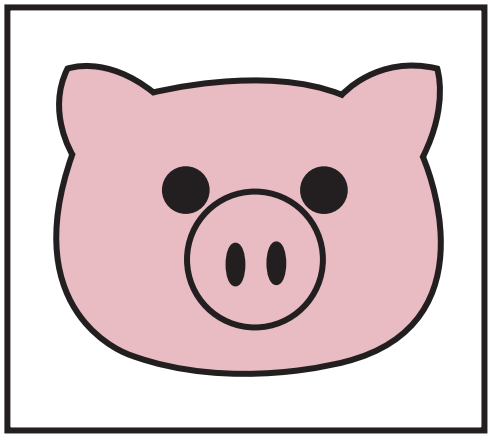

Frog

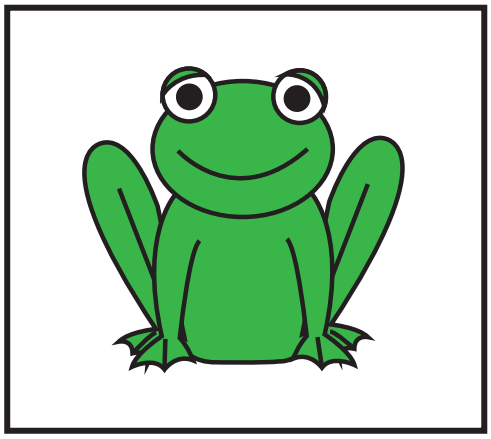

Ant

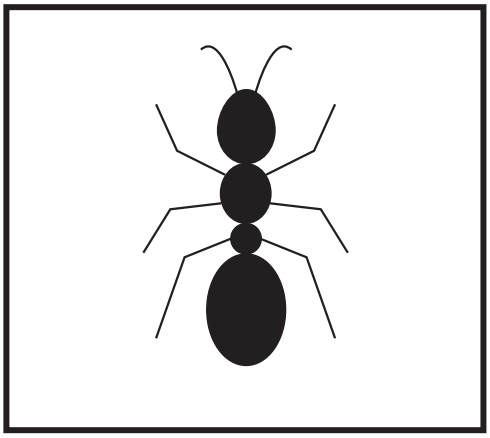

Symmetry In Animals

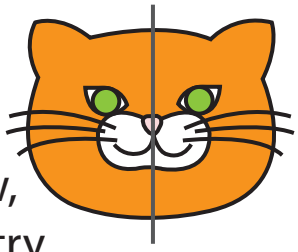

Now it's your turn! Using the space below, draw an animal that demonstrates symmetry.

Remember, whatever you draw on the right side must be drawn the same on the left side. Your animal must be balanced!

Symmetry In Nature

Draw a line through each object from nature to show its symmetry.

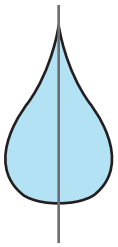

Rainbow

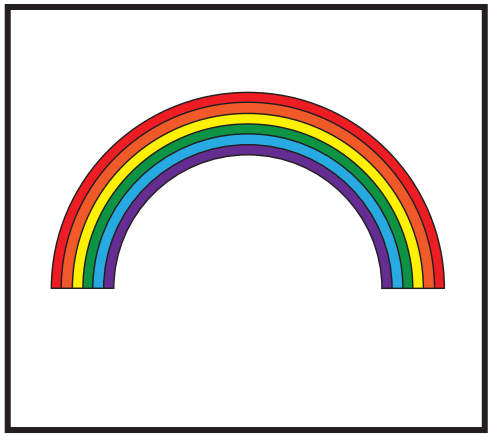

Apple

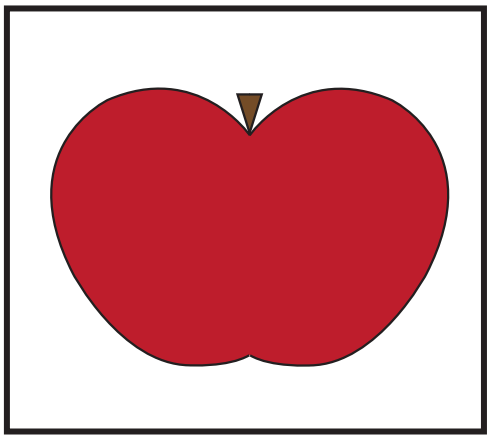

Snowflake

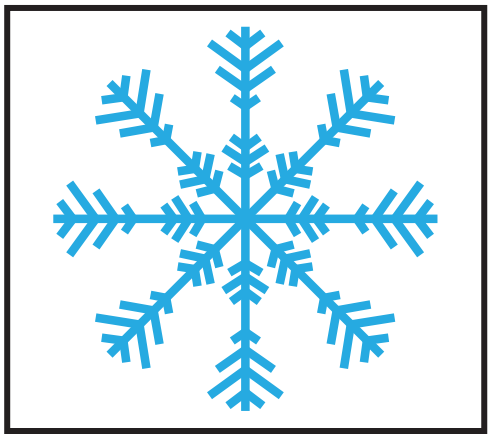

Flower

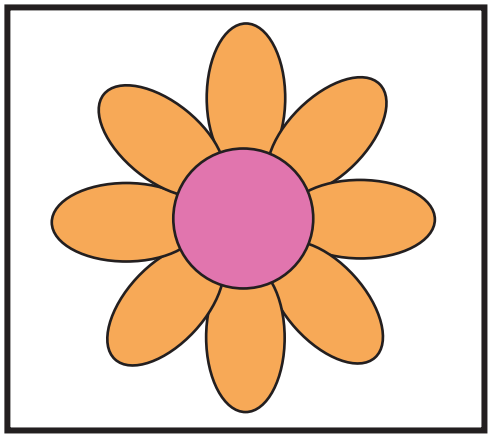

Watermelon Slice

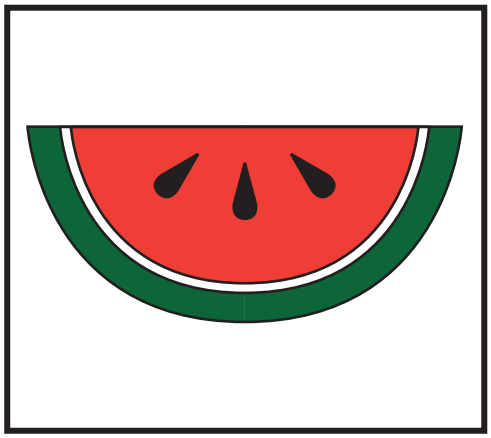

Leaf

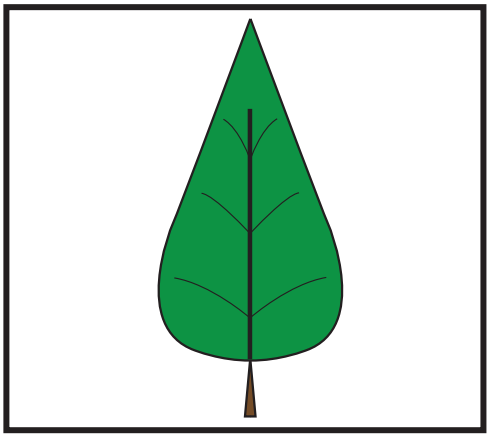

Symmetry In Nature

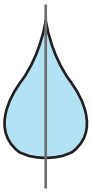

Now it's your turn! Using the space below, draw something from nature that demonstrates symmetry.

Remember, whatever you draw on the right side must be drawn the same on the left side. Your object must be balanced!

Symmetry Scavenger Hunt

Find something symmetrical for each item on the list!

1. Find something that is square: _____
2. Find something that is a cylinder: _____
3. Find something that is a diamond: _____
4. Find something that is a sphere: _____
5. Find something that is a cube: _____
6. Find an animal that is symmetrical: _____
7. Find something in nature that is symmetrical: _____
8. Find a symmetrical building: _____
9. Find something in your kitchen that is symmetrical:
   What did you find?

   _____

   Draw it here →

10. Find something in your bedroom that is symmetrical:
    What did you find?

    _____

    Draw it here →

Great job!